G3-28: Flips and Slides

1. For each pair of figures, circle the answer that tells you how to move one shape onto the other.

a) 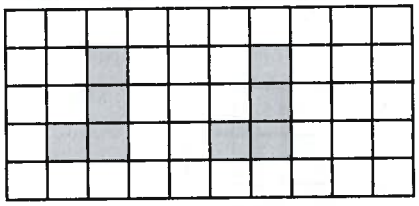

Slide

Flip

b) 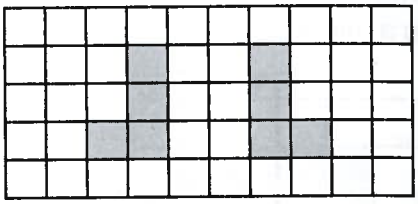

Slide

Flip

c) 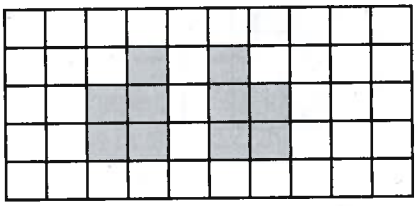

Slide

Flip

d) 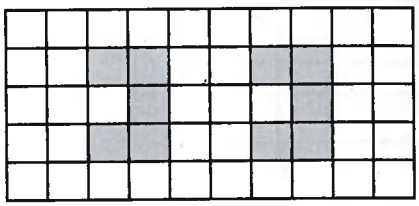

Slide

Flip

e) 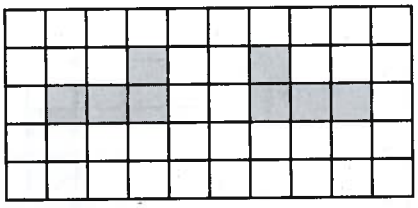

Slide

Flip

f) 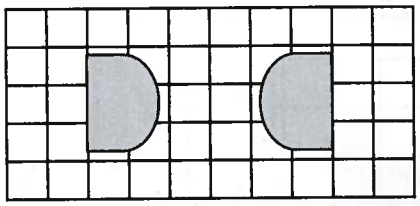

Slide

Flip

What is the difference between a shape that has slid and a shape that has flipped?

_____

_____

2. For each pair of shapes below, write **slide** or **flip** under the box.

a) 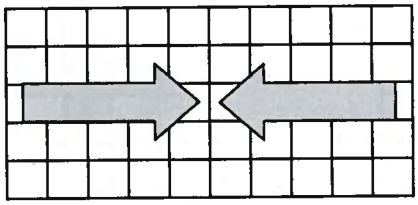

_____

b) 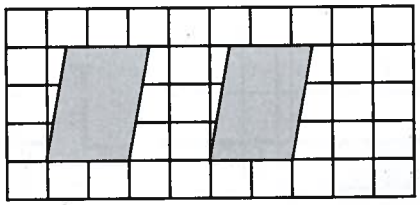

_____

c) 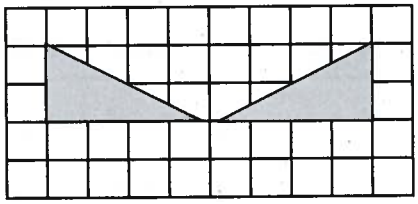

_____

d) 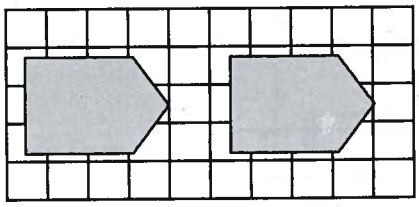

_____

3. Are the pairs of shapes in Question 2 congruent? Explain.

_____

_____