G3-32: Flips, Slides and Turns

1. In each question below, the figure has changed position. Did it flip, slide, or turn? Circle the correct answer. (Two questions have more than one answer. Can you find them?)

a)

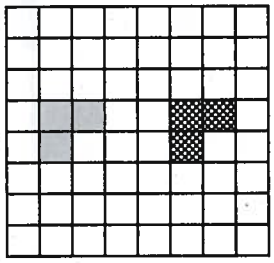

Flip Slide Turn

b)

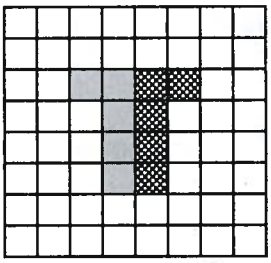

Flip Slide Turn

c)

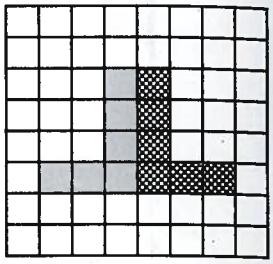

Flip Slide Turn

d)

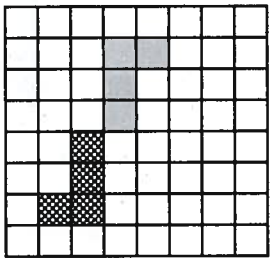

Flip Slide Turn

e)

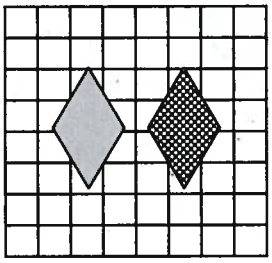

Flip Slide Turn

f)

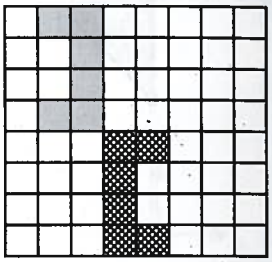

Flip Slide Turn

g)

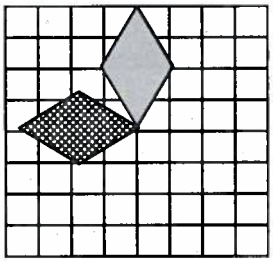

Flip Slide Turn

h)

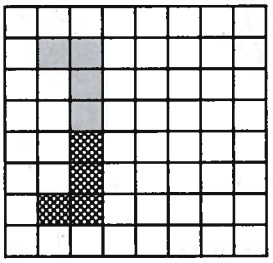

Flip Slide Turn

i)

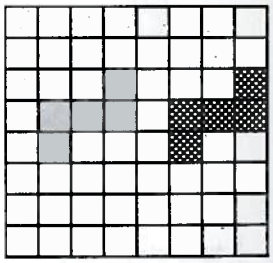

Flip Slide Turn

j)

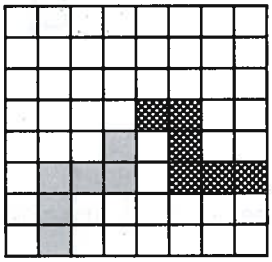

Flip Slide Turn

k)

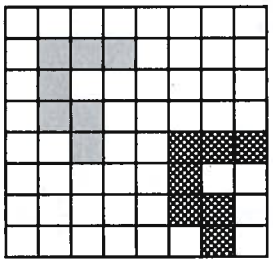

Flip Slide Turn

l)

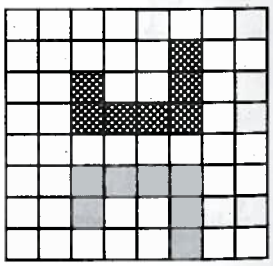

Flip Slide Turn