j) 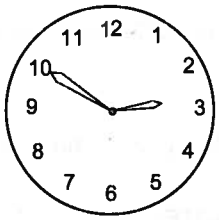

☐☐:☐☐

k) 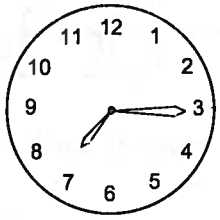

☐☐:☐☐

l) 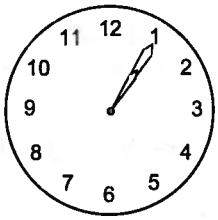

☐☐:☐☐

m) 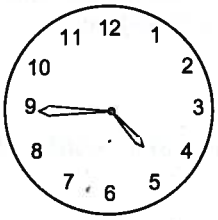

☐☐:☐☐

n) 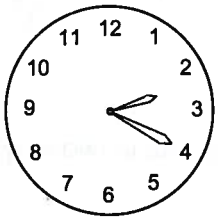

☐☐:☐☐

o) 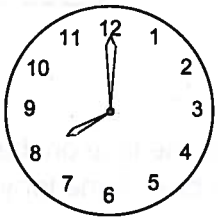

☐☐:☐☐

p) 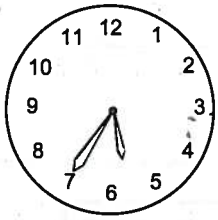

☐☐:☐☐

q) 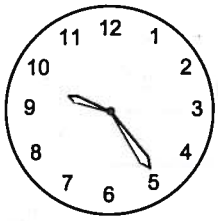

☐☐:☐☐

r) 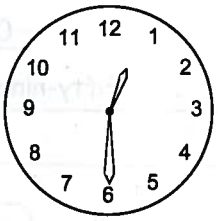

☐☐:☐☐

BONUS

2. Draw in the hour hands and the minute hands so the clock reads …

a) 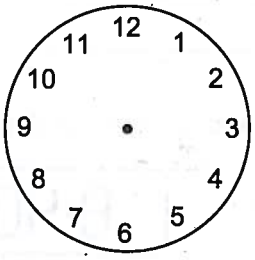

0 9 : 3 0

b) 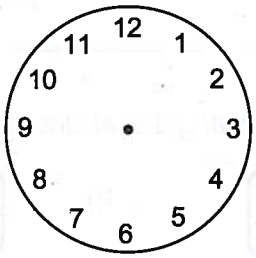

1 1 : 1 5

c) 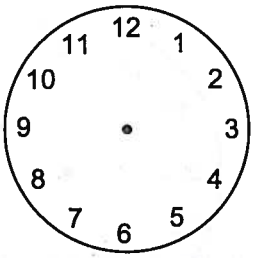

0 2 : 5 0

d) 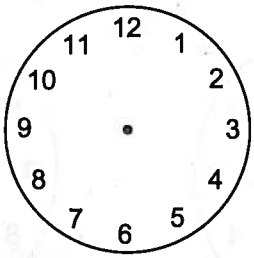

1 0 : 4 5